Addition
Worksheet

Date: _____ Name: _____

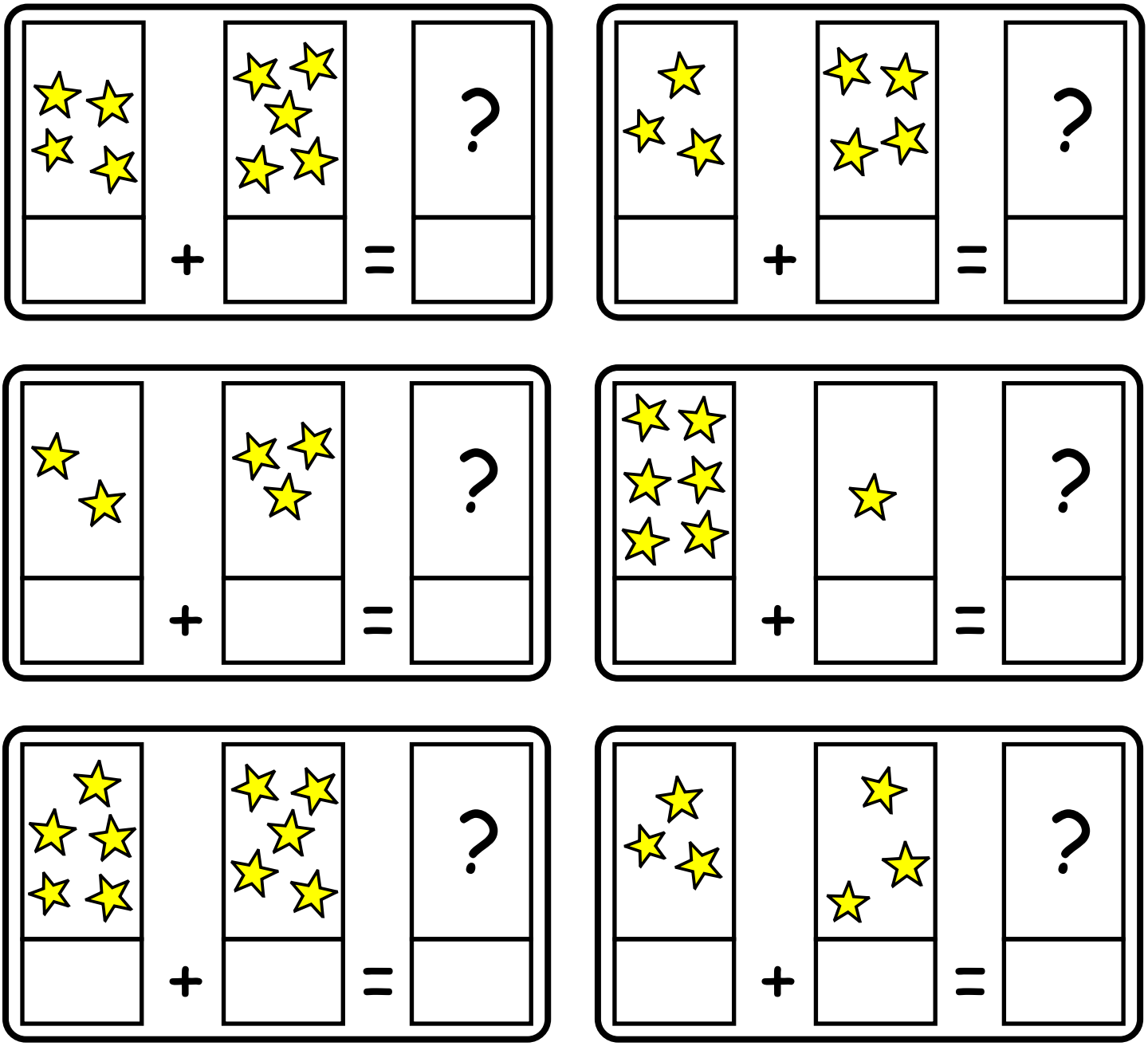

Count the stars. How many added together?

© AlienSchooler.com