Draw More or Fewer

Date: _____

Name: _____

Count the number of objects in the first box.
Then draw more or fewer.

1.

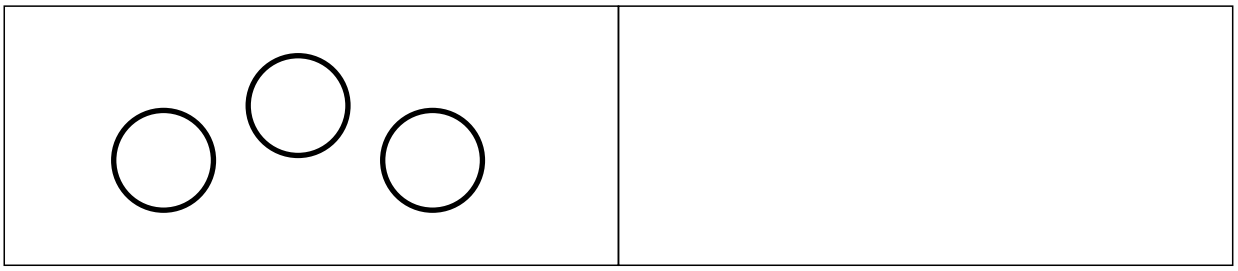

Draw a group with <u>more</u> circles.

2.

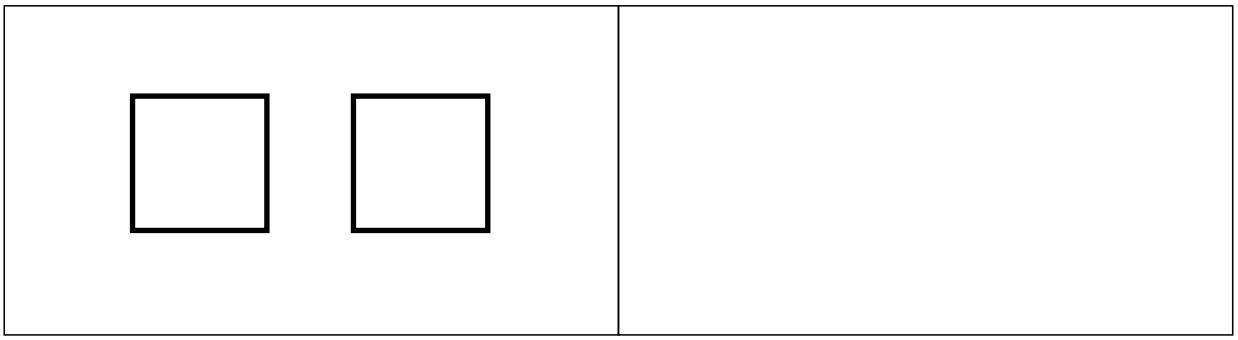

Draw a group with <u>fewer</u> squares.

3.

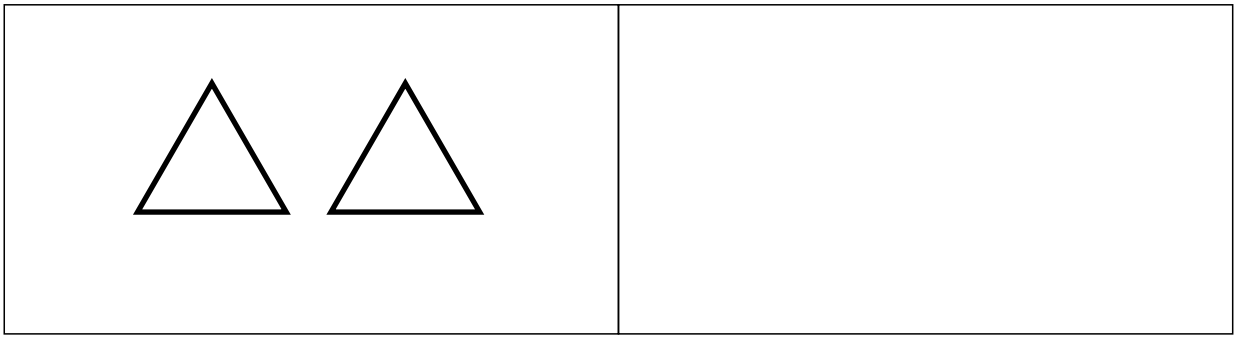

Draw a group with <u>more</u> triangles.

© AlienSchooler.com