More than / Less than

Date: _____

Name: _____

1 2 3 4 5 6 7 8 9 10 11 12 13 14 15 16 17 18 19 20

1. Circle the group that has more than the other.

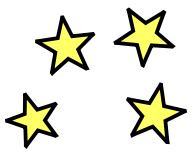

_____

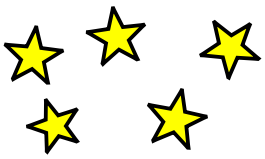

_____

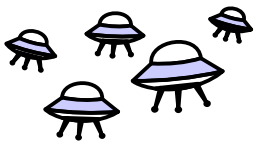

_____

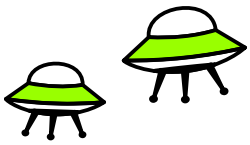

_____

2.Circle the correct word.

3 more than / less than 6

7 more than / less than 5

4 more than / less than 2

9 more than / less than 8

3. Count and write how many black dots in each group.
Then circle "more" or "less".

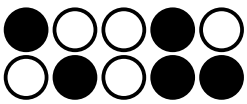

more / less

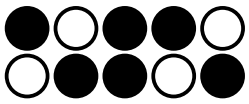

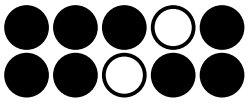

more / less

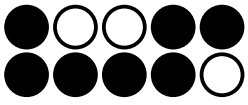

© AlienSchooler.com