More than / Less than

Date: _____

Name: _____

1.

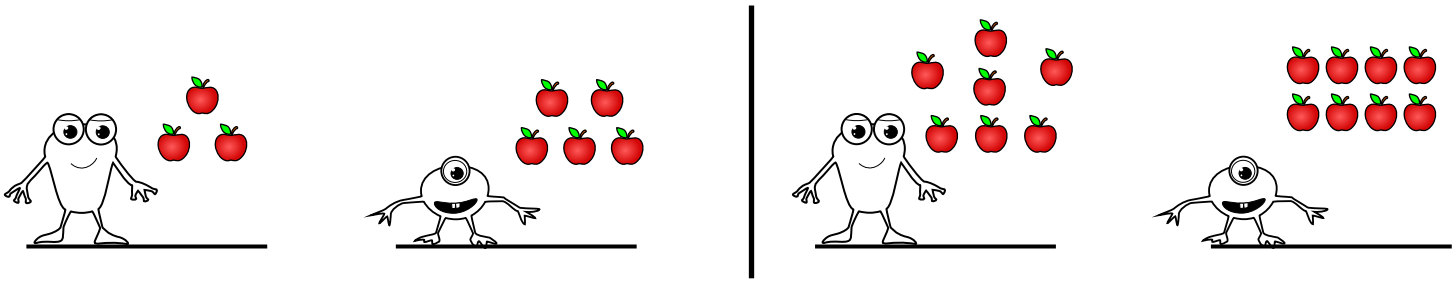

Who has more apples?
   Circle the group that has more than the other.

2. Draw a line to the correct number.

7 is more than •

8 is less than •

• 9

• 6

• 7

12 is more than •

17 is less than •

• 16

• 11

• 19

3. Circle the biggest number in each group.

9 4 6 1 3 5 7 2 5 8 10 17 9 18

3. Circle the smallest number in each group.

4 2 9 7 3 7 3 9 5 2 16 9 10 11

© AlienSchooler.com