Name _____ Date _____

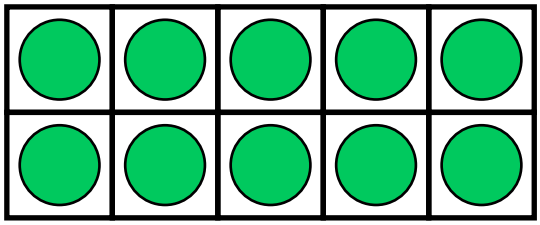

How many dots? _____

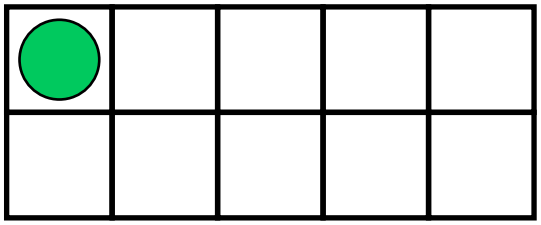

How many dots? _____

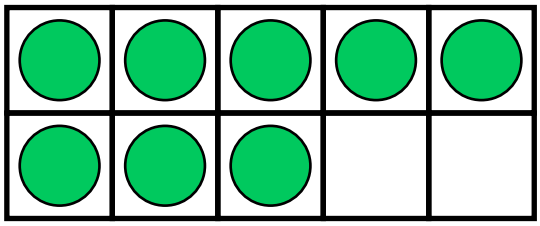

How many dots? _____

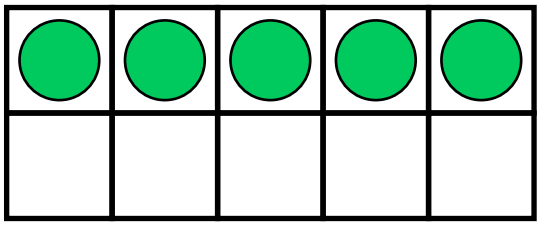

How many dots? _____

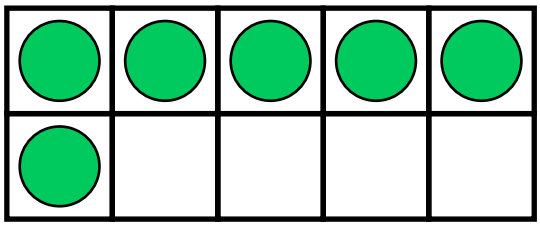

How many dots? _____

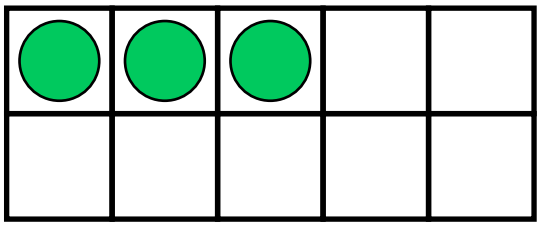

How many dots? _____

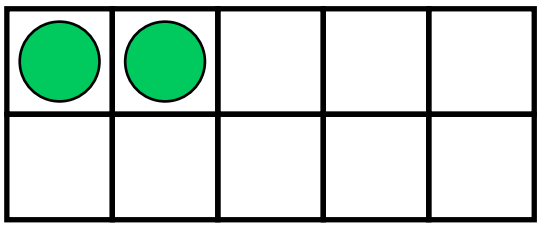

How many dots? _____

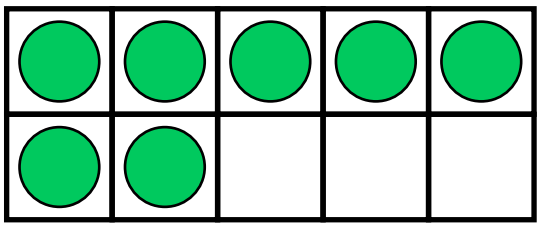

How many dots? _____

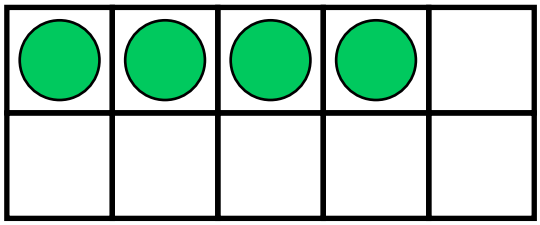

How many dots? _____

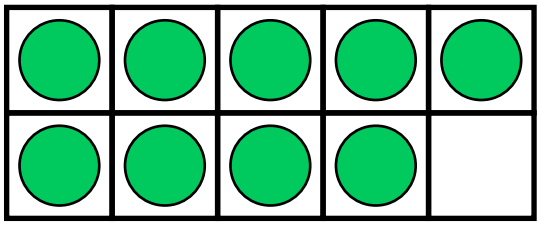

How many dots? _____

© AlienSchooler.com